FEELING HAPPY

1 Circle one number from each box that multiply together to give an answer between 400 and 500.

Box 1	Box 2
9 4 2 3 7	33 25 63 94

For this question you may have to try several combinations of numbers before you find the correct calculation. Please show all your workings out!

2 43 x 35

3 Work out these calculations to find the missing number.

(a) 17 x 14 = 23 ☐

(b) 33 x 18 = 59 ☐

Pssst! There are 31 days in May!

4 Felicity spends 45 minutes reading every day.

How long does Felicity spend reading during the month of May?

FEELING HAPPY

ANSWERS

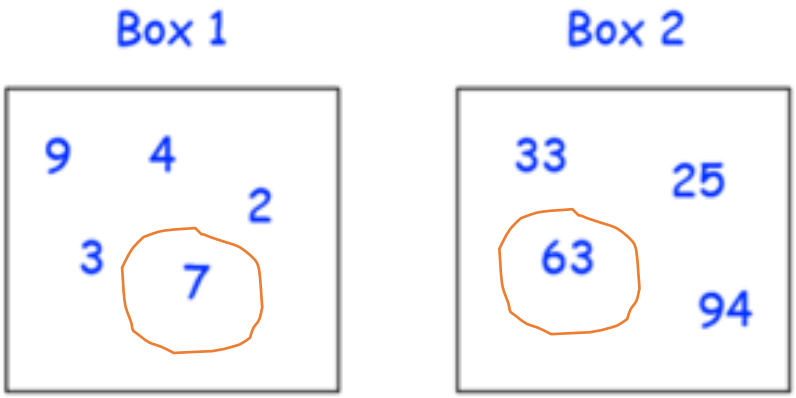

1 Circle one number from each box that multiply together to give an answer between 400 and 500.

For this question you may have to try several combinations of numbers before you find the correct calculation. Please show all your workings out!

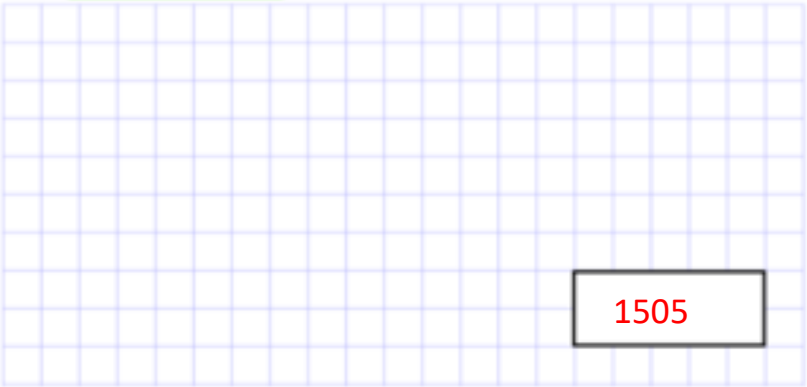

2 43 x 35

1505

3 Work out these calculations to find the missing number.

(a) 17 x 14 = 23 8

(b) 33 x 18 = 59 4

4 Felicity spends 45 minutes reading every day.

Pssst! There are 31 days in May!

How long does Felicity spend reading during the month of May?

45 x 31 or 31 x 45 = 1395 minutes reading.